Splitsen met 10. Werkblad 1.

	15 = 10 + .	4
	17 = 10 + .	7
	14 = 10 + .	5
	19 = 10 + .	8
	11 = 10 + .	9
	18 = 10 + .	1

Antwoorden: Splitsen met 10. werkblad 1

	14 = 10 + 4
	17 = 10 + 7
	15 = 10 + 5
	18 = 10 + 8
	19 = 10 + 9
	11 = 10 + 1

www.kleutergroep.nl