Splitsen van 5

| | | |
|---|---|---|
| | 2 + . = 5 | 4 |
| | 4 + . = 5 | 3 |
| | 0 + . = 5 | 0 |
| | 1 + . = 5 | 2 |
| | 3 + . = 5 | 5 |
| | 5 + . = 5 | 1 |

# Antwoorden: Splitsen van 5.

| | |
|---|---|
| | 1 + 4 = 5 |
| | 2 + 3 = 5 |
| | 5 + 0 = 5 |
| | 3 + 2 = 5 |
| | 0 + 5 = 5 |
| | 4 + 1 = 5 |

www.kleutergroep.nl