Splitsen van 9 a.

	1 + . = 9	0
	3 + . = 9	7
	8 + . = 9	8
	5 + . = 9	6
	2 + . = 9	1
	9 + . = 9	4

Antwoorden: Splitsen van 9 a.

	9 + 0 = 9
	2 + 7 = 9
	1 + 8 = 9
	3 + 6 = 9
	8 + 1 = 9
	5 + 4 = 9

www.kleutergroep.nl